Rhythm Quiz

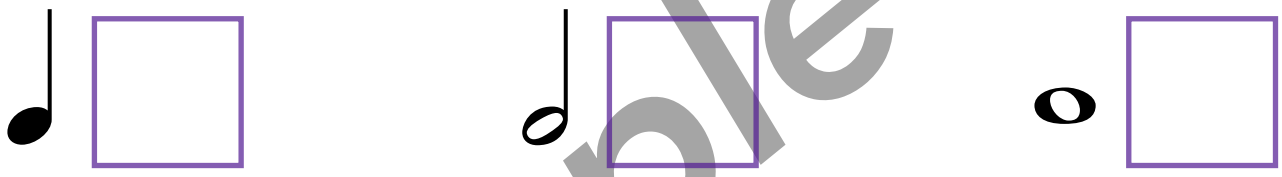

How many **beats** do these notes last for?

Add up the number of **beats**, write your answer in the **purple boxes**:

1) 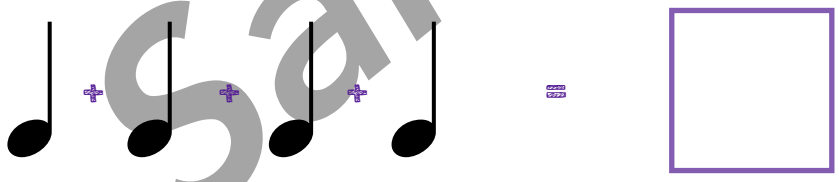

2) 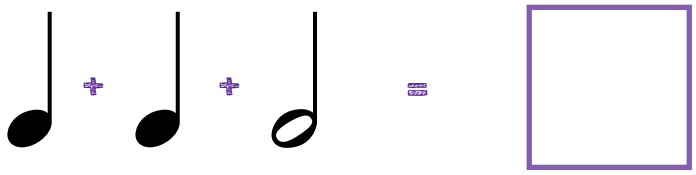

3) 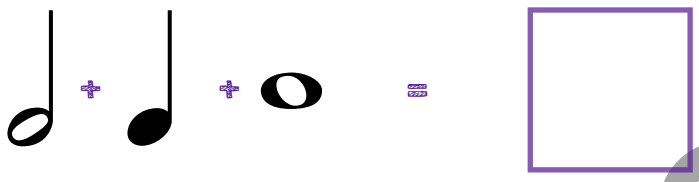

4) 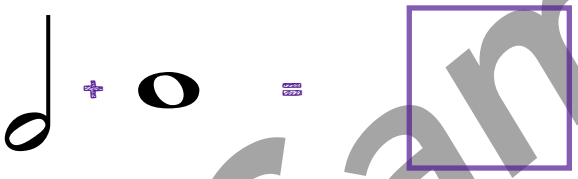

5) 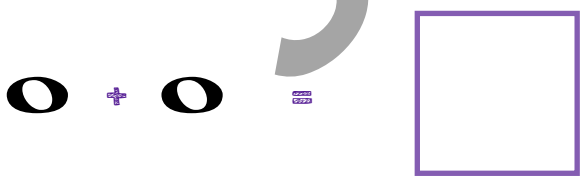

Sample
Sample

Rhythm Quiz

Draw **one note** under each **purple star** to complete these questions:

1) ♩ + ★ = 2

2) ★ + ♩ + ♩ = 4

3) ♩ + ★ = 3

4) 𝅗𝅥 + ★ = 6

5) ♩ + ★ + ♩ = 3

Sample

Sample